Investigating Switches

See how many of the following types of switches you can find and note down its use (i.e. switch for a light). Then tally the number of times you found it and write down the total.

Type of Switch	Use	Tally	Total
Paddle switch 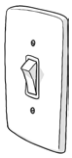			
Key switch 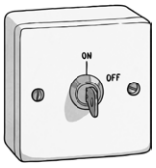			
Push button switch 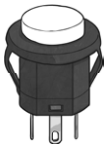			
Toggle switch 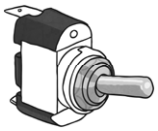			
Selector switch 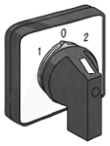			
Dimmer switch 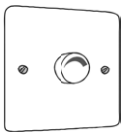			
Pull switch 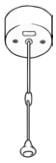			
Slide switch 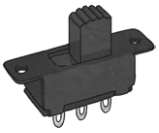			